D 112377 **(Pages : 3)** **Name.....**

Reg. No.....

FIRST SEMESTER (CUFYUGP) DEGREE EXAMINATION NOVEMBER 2024

Computer Application

BCA1CJ103—DISCRETE STRUCTURES FOR COMPUTER APPLICATIONS

(2024 Admission onwards)

Time : Two Hours Maximum : 70 Marks

Section A

Answer **all** *questions.*
Each question carries 3 *marks.*
(*Ceiling* 24 *marks*).

1. Define simple and compound propositions with examples.
2. Define Universal Quantifier.
3. Show that $\neg(p \leftrightarrow q)$ and $p \wedge \neg q$ are logically equivalent.
4. Define sets. Give any *two* methods for representing sets.
5. What is partition of a set ?
6. Define Bipartite graph.
7. Define the following with example : (a) Path ; and (b) Walk.
8. What is graph colouring ?
9. Define isolated and pendant vertices with examples.
10. Draw a binary tree and write which is the root, internal vertices and leaves.

Turn over

Section A

Answer **all** *questions.*

Each question carries 6 *marks.*

(*Ceiling* 36 *marks*).

11. Construct truth table for : (a) $p \oplus q \rightarrow p \oplus \neg q$; and $(p \vee q) \wedge \neg r$.

12. Write a short note on prepositional equivalencies.

13. Consider the functions $f(x) = 2x + 3$, $g(x) = 3x + 2$. What is the composition of f and g ? What is the composition of g and f ?

14. Let f be the function from R to R with $f(x) = x^2$ .Is f invertible ?

15.

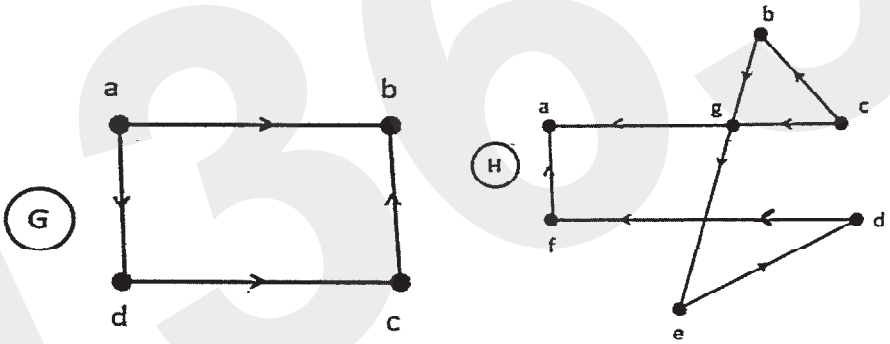

Which of the directed graphs have Euler Circuit ? Of those that do not. Which have an Euler Path.

16. Explain Travelling Sales Man Problem.

17. Prove that a full m-ary tree with I internal vertices contains $n = mi + 1$ vertices.

18.

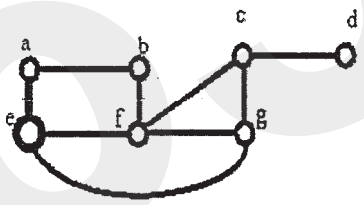

Define spanning tree of a connected graph. Find the spanning tree of the following graph.

Section C

Answer any **one** *question.*

The question carries 10 *marks.*

19. Define bijective function. Give examples.

20.

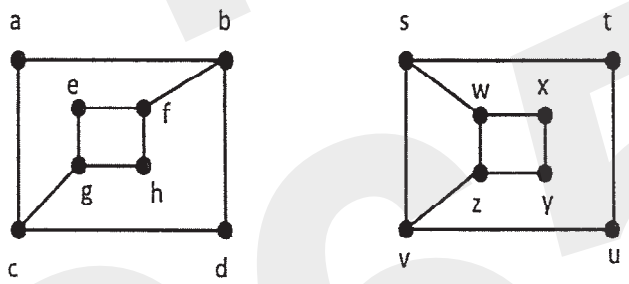

Determine whether the following graph are isomorphic or not ? Explain.

(1 × 10 = 10 marks)